Tiny Multiple Choice Test

ID

Name

Question 1
What is a newt?

- *a* ☐ A unit of gravity
- *b* ☐ A small animal

Question 2
What is the correct URL encoding of `"100% pure"`?

- *a* ☐ `100%+pure`
- *b* ☐ `100+%+pure`
- *c* ☐ `100%25+pure`

Example

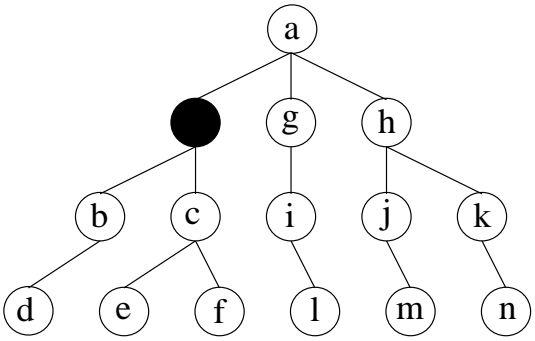

Consider the following example XML tree in which the *current* node is colored black:

Question 3
Which nodes belong to the `descendant` axis for the current node in the above example XML tree?

- *a* ☐ b,c,d,e,f
- *b* ☐ c,e,f
- *c* ☐ d,e,f
- *d* ☐ a,b,c,d,e,f

Question 4
Which nodes belong to the `preceding` axis for the current node in the above example XML tree?

- *a* ☐ It is empty.
- *b* ☐ a
- *c* ☐ b,c
- *d* ☐ a,b,c

Question 5

Which nodes belong to the `child` axis for the current node in the above example XML tree?

- *a* ☐ b,c
- *b* ☐ b,c,i,j,k
- *c* ☐ b,c,d,e,f
- *d* ☐ a